PRIMER TRIMESTRE
Unidad 1. Matemáticas

AR

Nombre y apellidos: .....

Curso: ..... **Fecha:** .....

Colorea.

más ● que ■

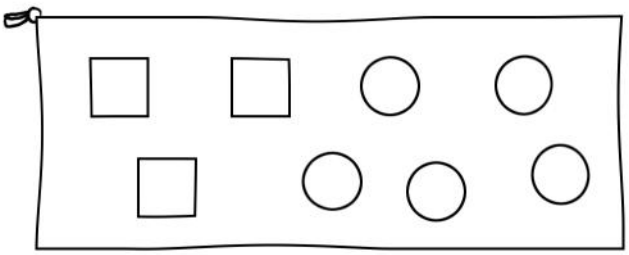

menos ▲ que ▬

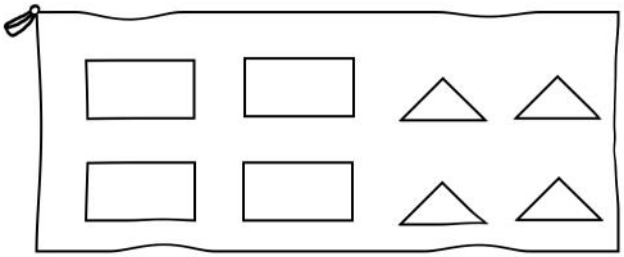

Escribe los números.

1 1

2 2

3 3

4 4

Cuenta y rodea el número que corresponda.

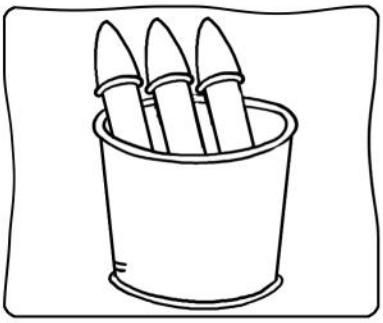

1 - 2 - 3 - 4

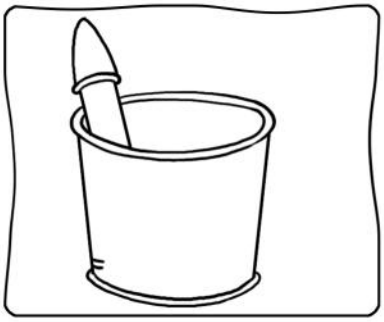

1 - 2 - 3 - 4

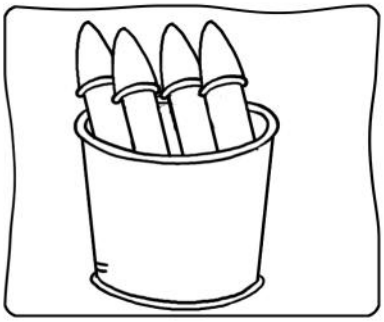

1 - 2 - 3 - 4

© GRUPO ANAYA, S.A., Me llevo tres 1, 2, 3. Educación Primaria. Material fotocopiable autorizado.