PRIMER TRIMESTRE
Unidad 2. Matemáticas

AA

Nombre y apellidos: .....

Curso: ..... **Fecha:** .....

Colorea así: 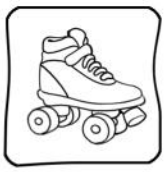 → verde 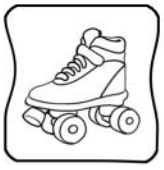 → rojo

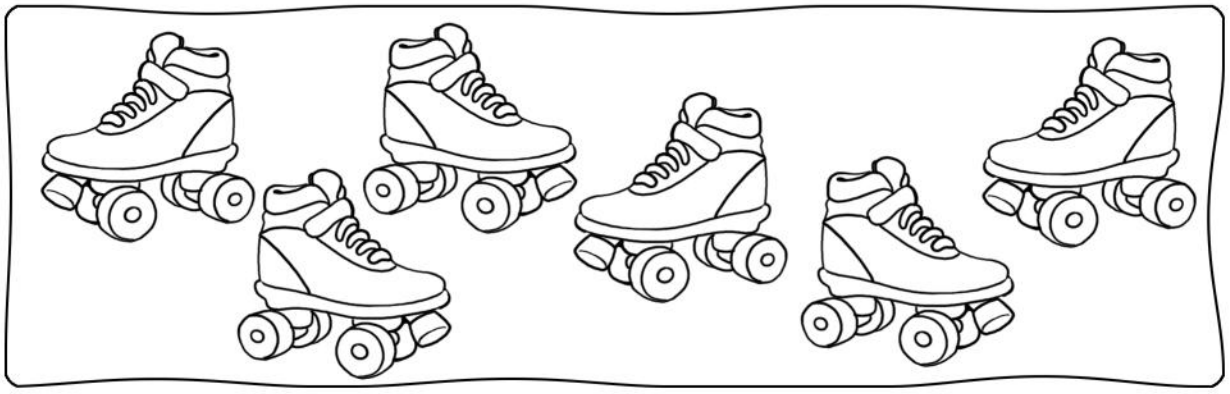

Dibuja y completa.

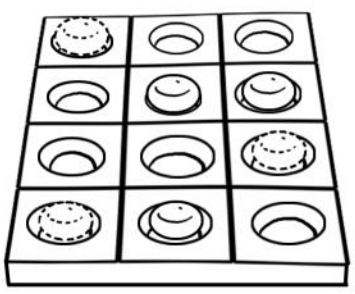

3 + ☐ = 6

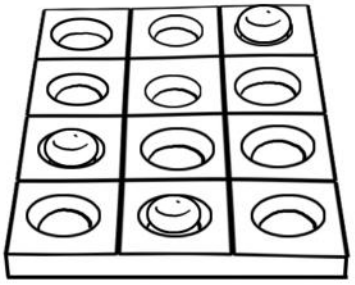

☐ + ☐ = 5

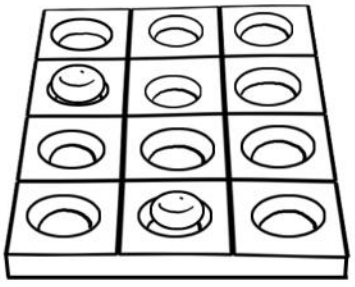

☐ + ☐ = 4

Completa.

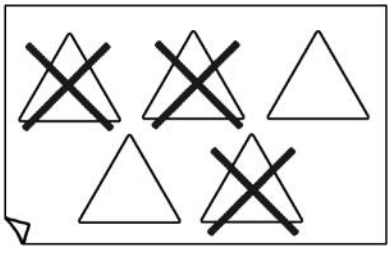

5 − ☐ = 2

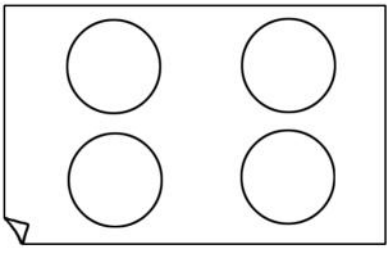

☐ − ☐ = 0

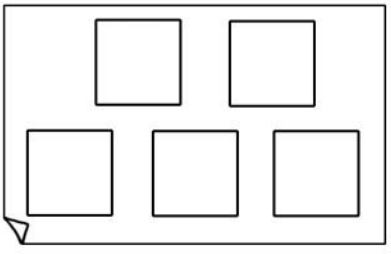

☐ − 1 = ☐

© GRUPO ANAYA, S.A., Me llevo tres 1, 2, 3. Educación Primaria. Material fotocopiable autorizado.